Flow of Matter & Energy

In:

- Describe what happens to most of the energy an organism consumes:

_____
_____
_____
_____

Pyramid of Energy

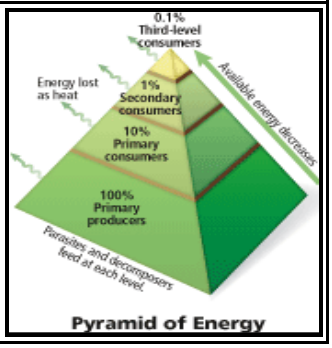

Description:

Pyramid of Biomass

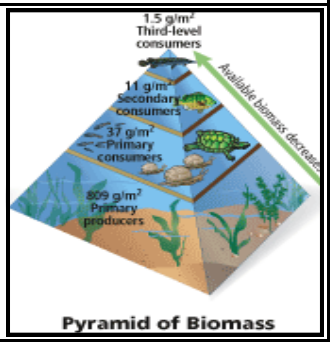

Description:

Pyramid of Numbers

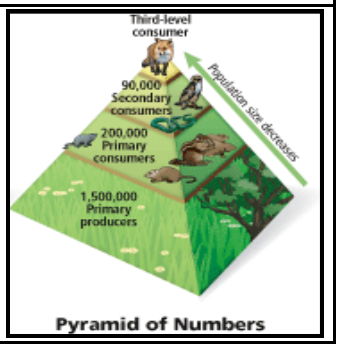

Description:

Pyramids of Ecology

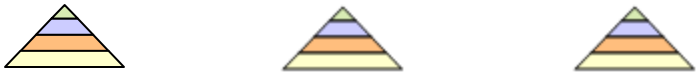

Energy Flow:

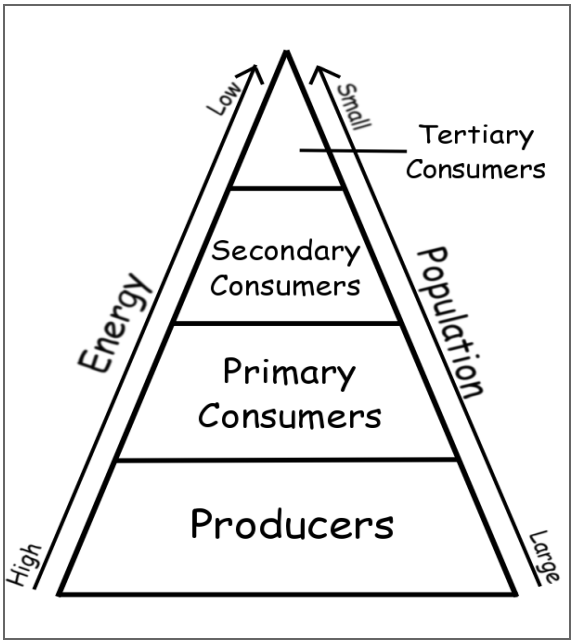

10% Energy Rule

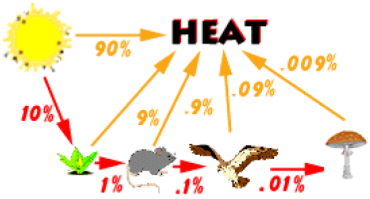

Explain in your own words the 10% energy rule in an ecosystem:

Explain why are there fewer top-level predators in a food chain or food web: